Po

A VRAŤ NEPOSEDY.

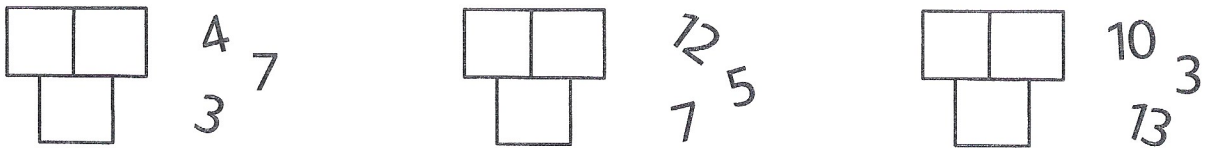

B VRAŤ NEPOSEDY.

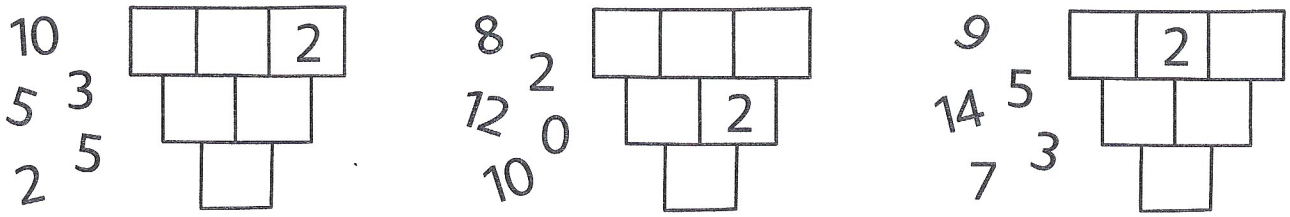

C VRAŤ NEPOSEDY.

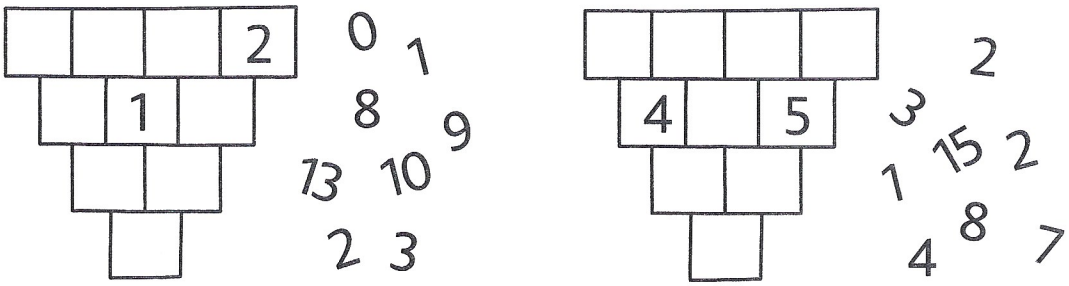

© H-mat, o.p.s., 2018, www.h-mat.cz

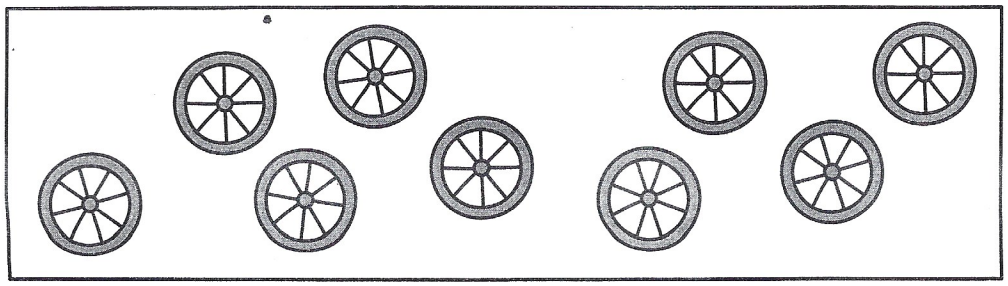

A KOLIK TŘÍKOLEK JE MOŽNÉ VYROBIT ZE VŠECH KOLEČEK NA OBRÁZKU?

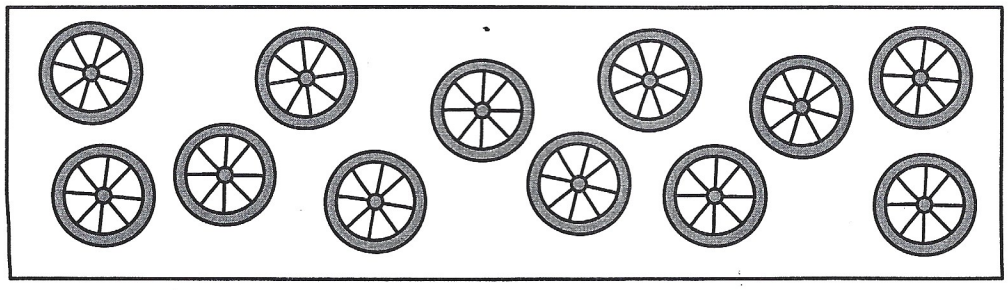

B KOLIK TŘÍKOLEK JE MOŽNÉ VYROBIT ZE VŠECH KOLEČEK NA OBRÁZKU?

C KOLIK TŘÍKOLEK JE MOŽNÉ VYROBIT Z 18 KOLEČEK?

© H-mat, o.p.s., 2018, www.h-mat.cz